15.3 Surface area

15.3 Corrective Assignment

Instructions: Find the area of each figure. Round to the nearest hundredth, if necessary.

1.

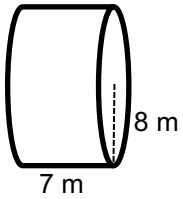

Surface Area: _____

2.

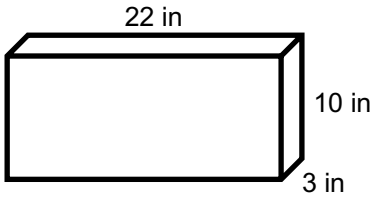

Surface Area: _____

3.

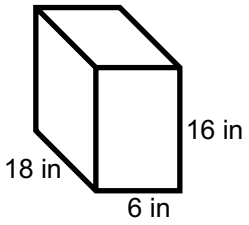

Surface Area: _____

4.

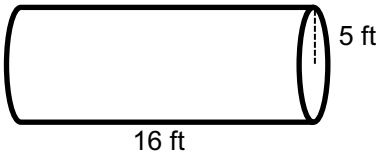

Surface Area: _____

5.

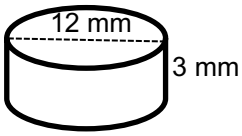

Surface Area:_____

6.

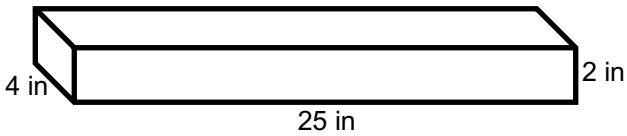

Surface Area: _____

Answers 15.3 CA #1

1. Surface Area = 753.6 m^2	2. Surface Area = 632 in^2
3. Surface Area = 984 in^2	4. Surface Area = 659.4 ft^2
5. Surface Area = 339.12 mm^2	6. Surface Area = 316 in^2

© The Algebros from FlippedMath.com